Announcements

- Quiz 2 starts tomorrow ~
- Free study day Friday (9/28 – no class ☺)

- Upcoming deadlines:
- Friday (9/28)
  - Written Assignment
- Tuesday (10/2)
  - PL HW

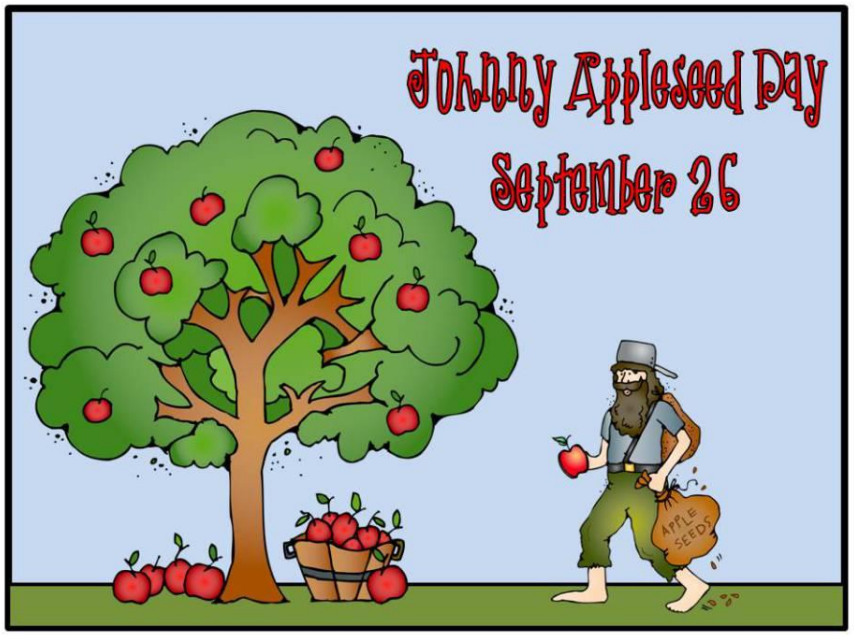

Objective

- Free body diagram for 2D rigid body
- Types of constraints
- Equations of equilibrium for 2D rigid body

Equilibrium in two-dimensional bodies

Why different support?

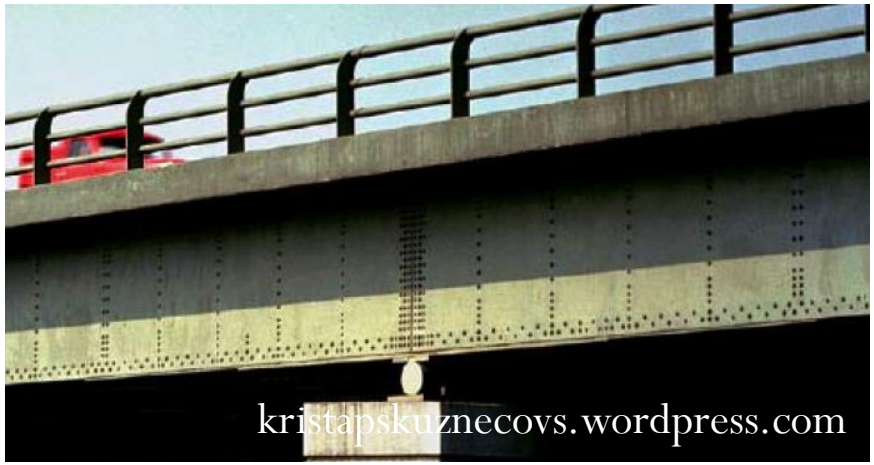

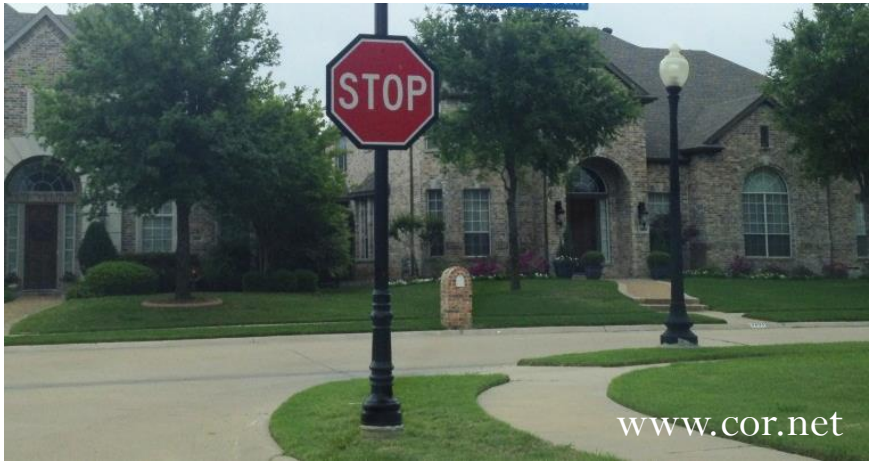

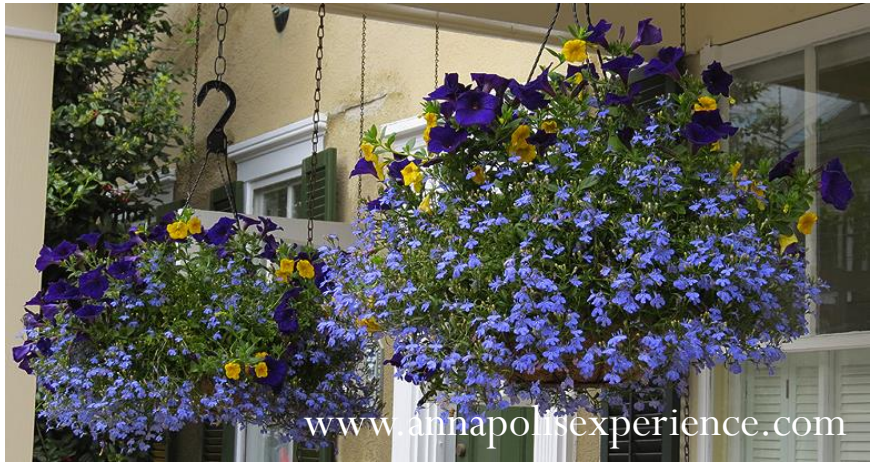

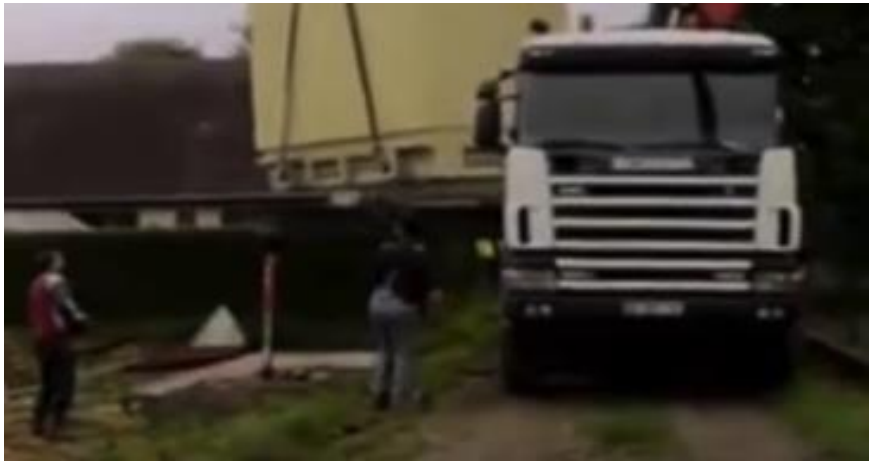

Equilibrium in two-dimensional bodies

Active Forces vs. Support reaction components

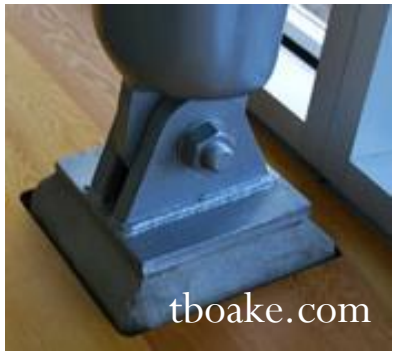

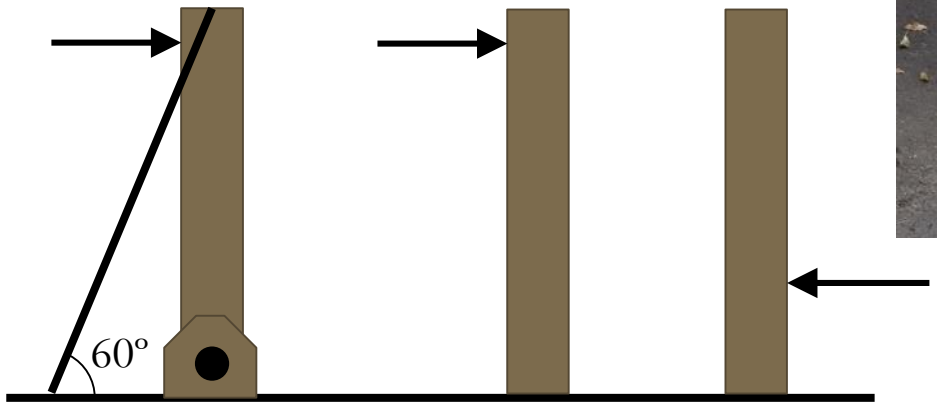

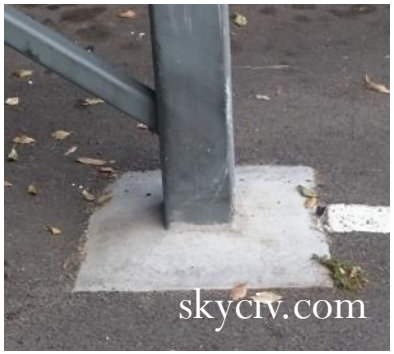

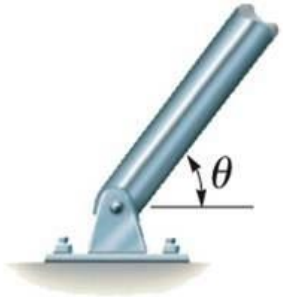

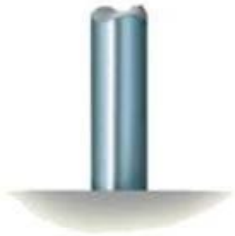

Free Body Diagrams

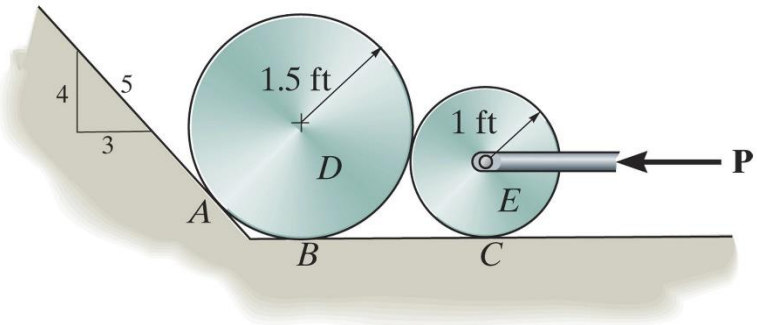

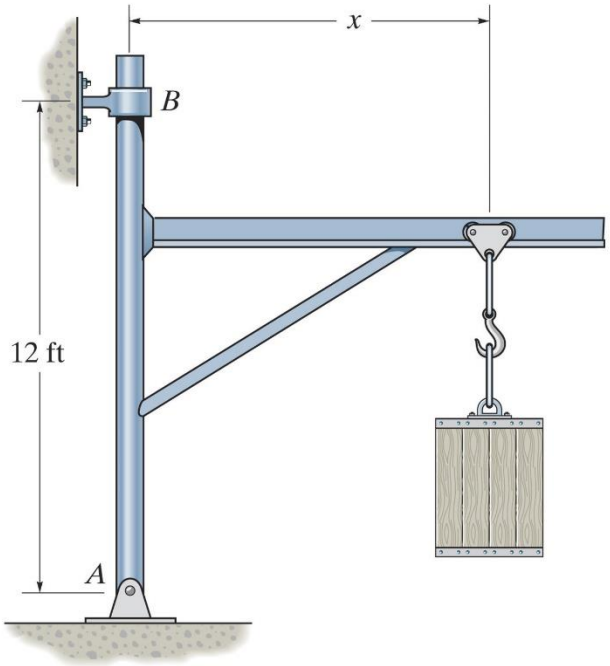

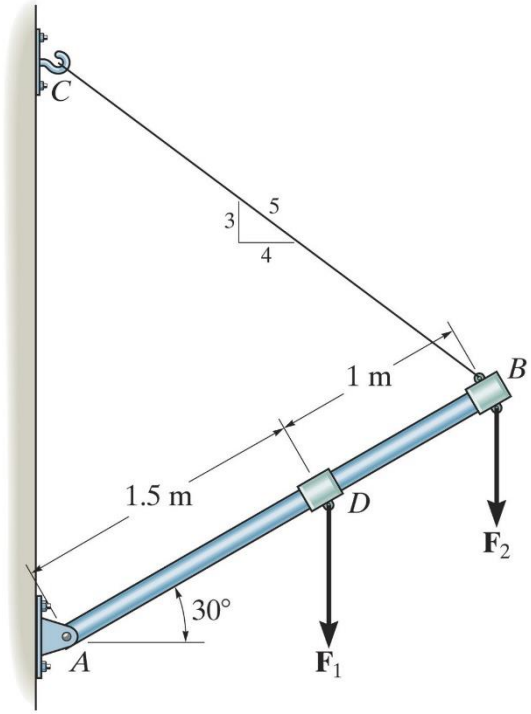

Constraints

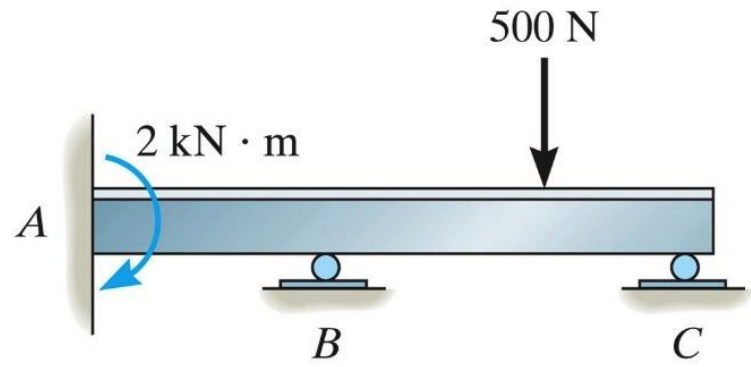

To ensure equilibrium of a rigid body, it is not only necessary to satisfy equations of equilibrium, but the body must also be properly constrained by its supports

- **Redundant constraints**: the body has more supports than necessary to hold it in equilibrium; the problem is STATICALLY INDERTERMINATE and cannot be solved with statics alone

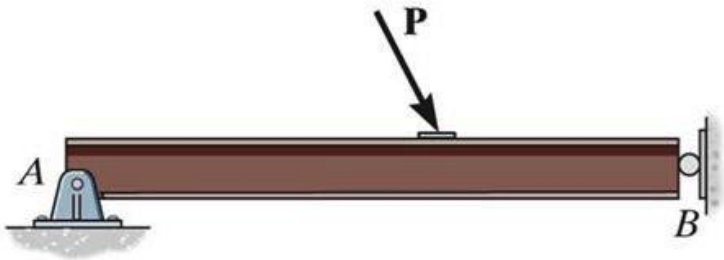

- **Improper constraints:** In some cases, there may be as many unknown reactions as there are equations of equilibrium. However, if the supports are not properly constrained, the body may become unstable for some loading cases.

Types of connectors

TABLE 5–1 Continued

Types of Connection	Reaction	Number of Unknowns
(8) 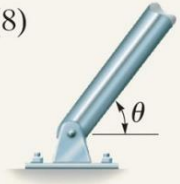 smooth pin or hinge	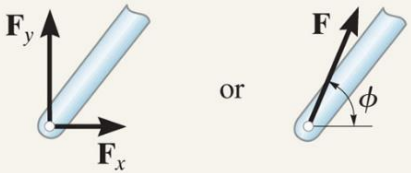	Two unknowns. The reactions are two components of force, or the magnitude and direction ϕ of the resultant force. Note that ϕ and θ are not necessarily equal [usually not, unless the rod shown is a link as in (2)].
(9) 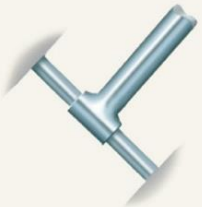 member fixed connected to collar on smooth rod	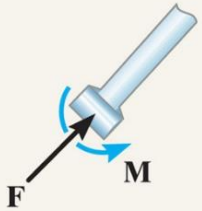	Two unknowns. The reactions are the couple moment and the force which acts perpendicular to the rod.
(10) 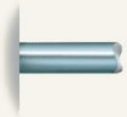 fixed support	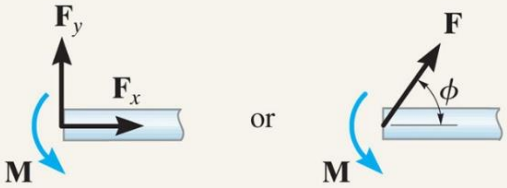	Three unknowns. The reactions are the couple moment and the two force components, or the couple moment and the magnitude and direction ϕ of the resultant force.

Copyright ©2016 Pearson Education, All Rights Reserved

Constraints

Proper, redundant, or improper constraints

a)

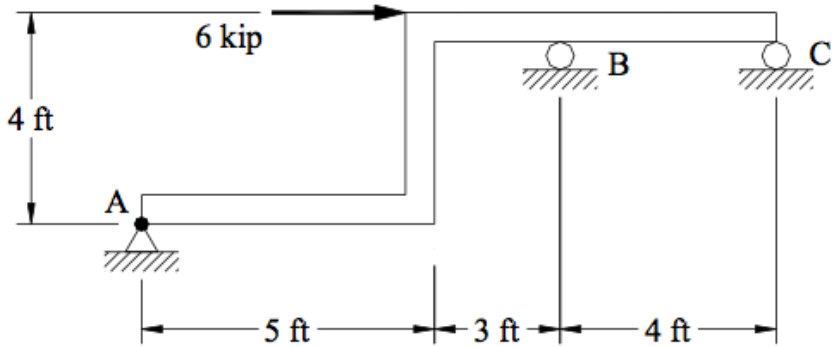

c)

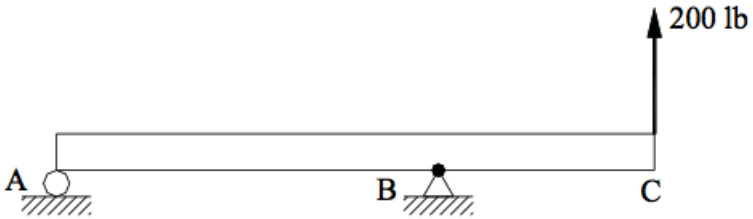

b)

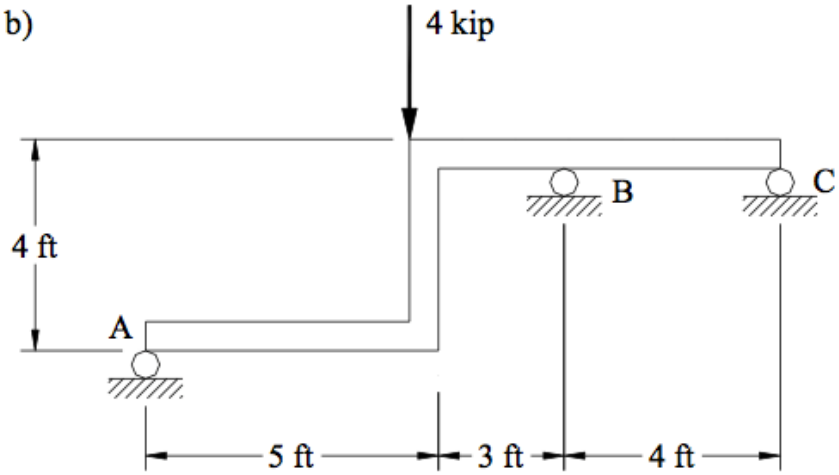

d)

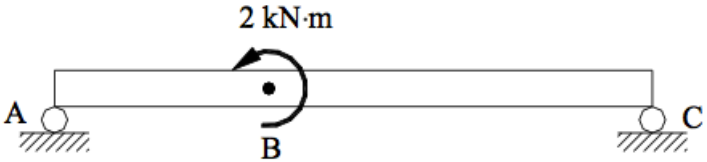

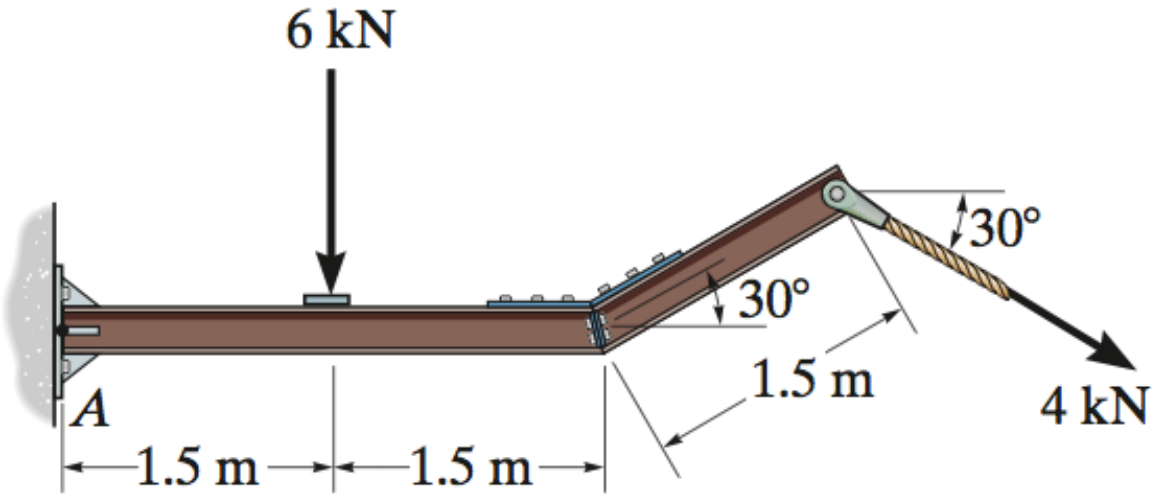

Determine the components of the support reactions at the fixed support A on the cantilevered beam.

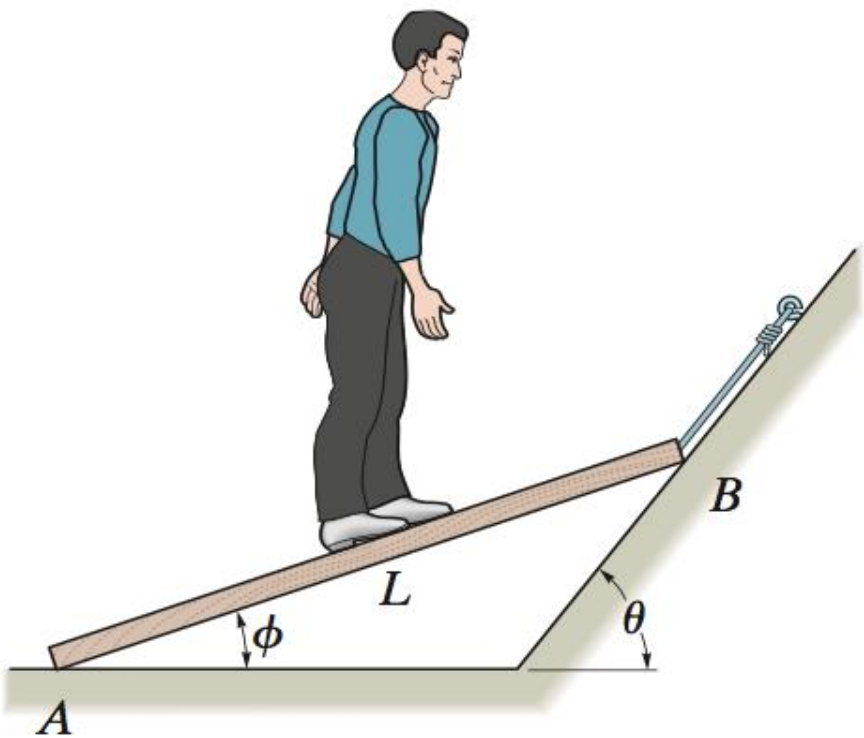

The man has a weight W and stands at the center of a plank with negligible weight. If the planes at A and B are smooth, determine the tension in the cord in terms of W and θ.

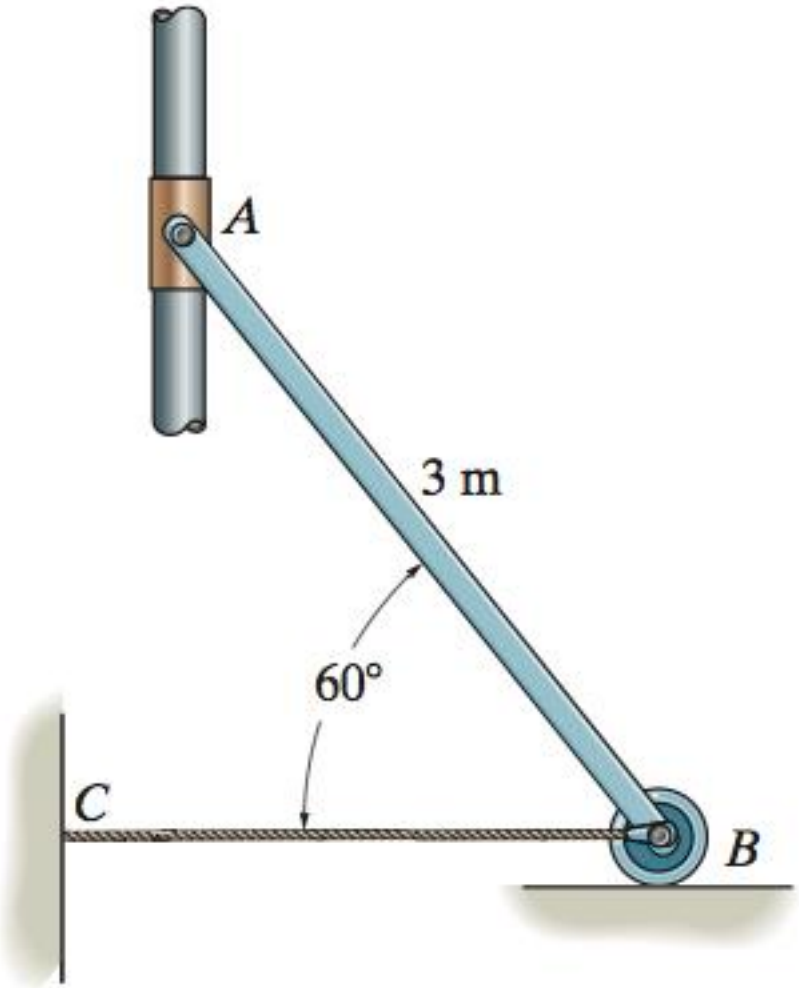

The uniform rod *AB* has a mass of 40 kg. Determine the force in the cable when the rod is in the position shown. There is a smooth collar at *A*.