Announcements

- CBTF Quiz 4 starts tomorrow (10/17-20)
  - Do HW14 on Prairie Learn to prepare
- Frame tutorial by Professor Kersh on Course Schedule

- Upcoming deadlines:
- Wednesday (10/18)
  - PL HW14
- Thursday (10/19)
  - ME HW15

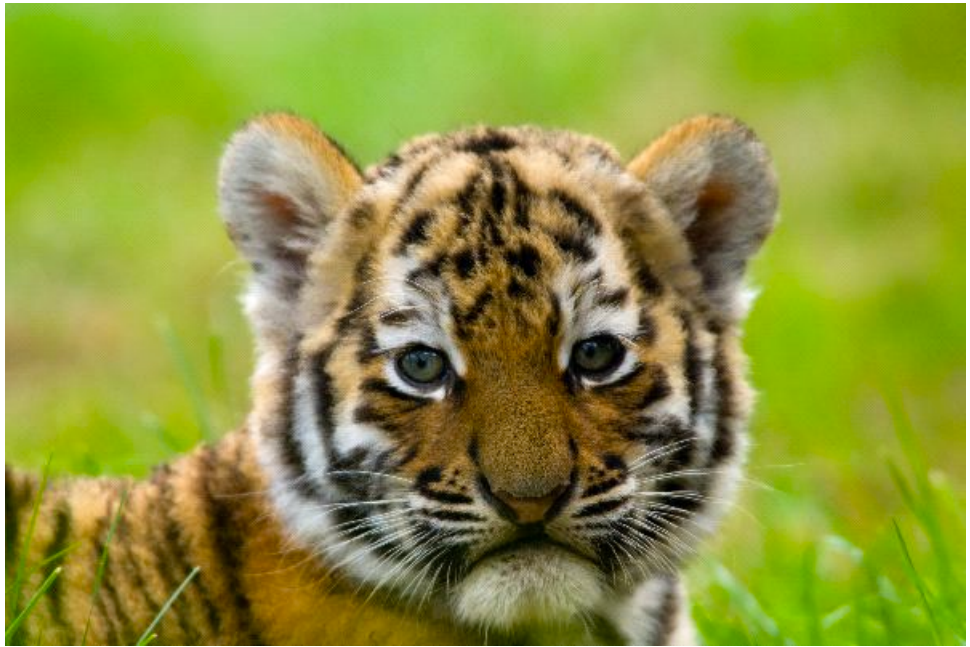

tigers-world.com

Recap: Frames and machines

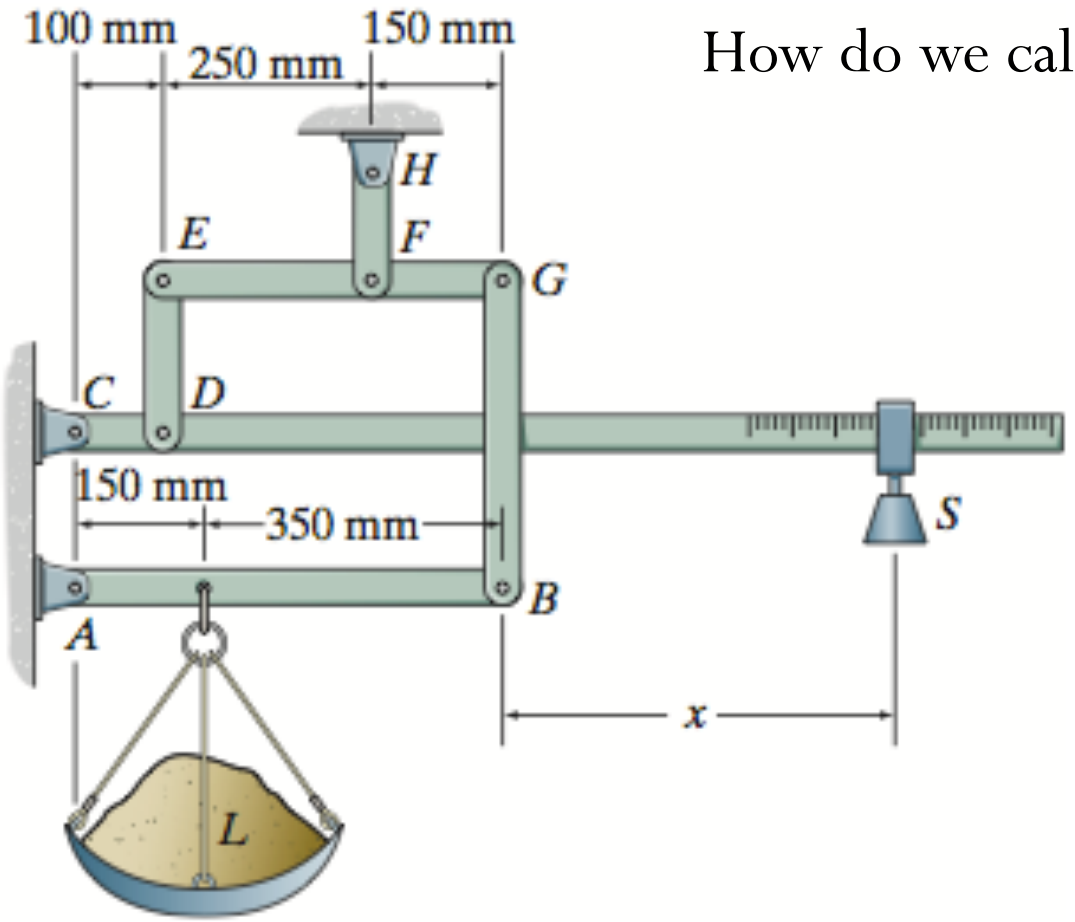

How do we calibrate a platform scale?

Machine/Tool Design

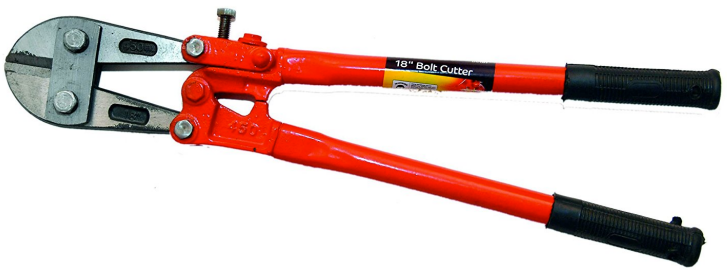

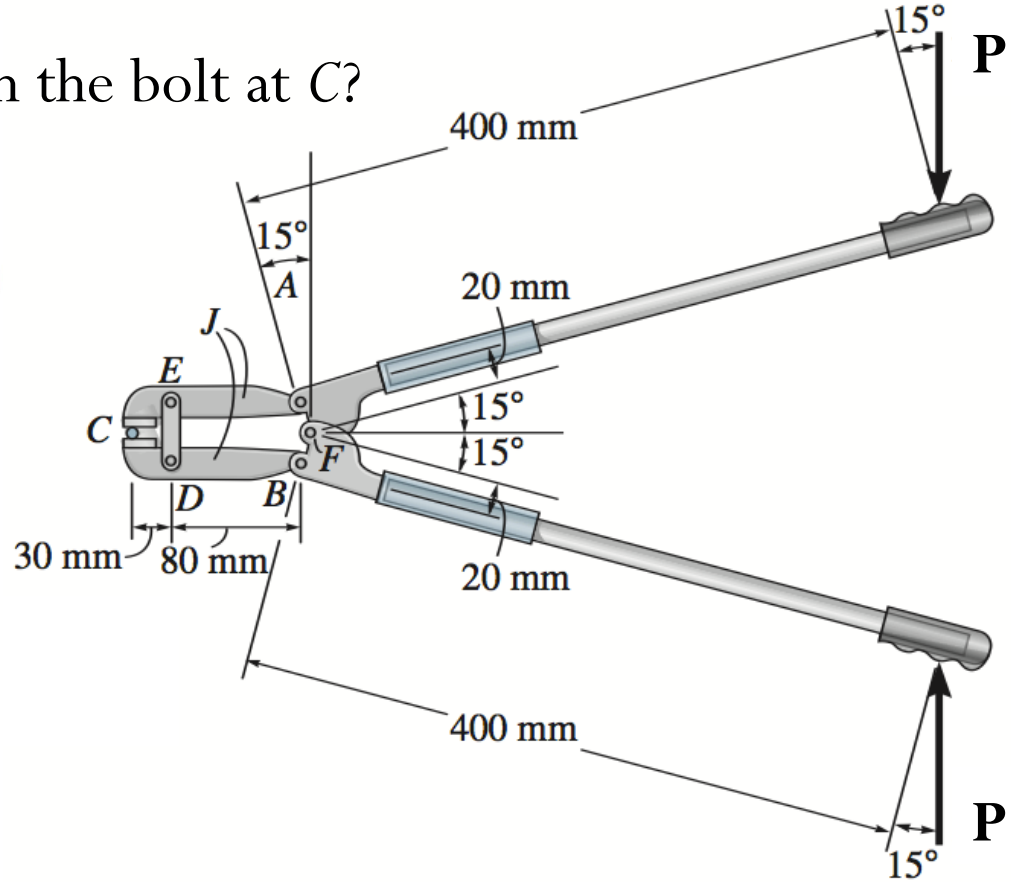

What is the force exerted on the bolt at *C*?

Chapter 7: Internal Forces

Goals and Objectives

- Determine the internal loadings in members using the method of sections

- Generalize this procedure and formulate equations that describe the internal shear and moment throughout a member

Internal loadings developed in structural members

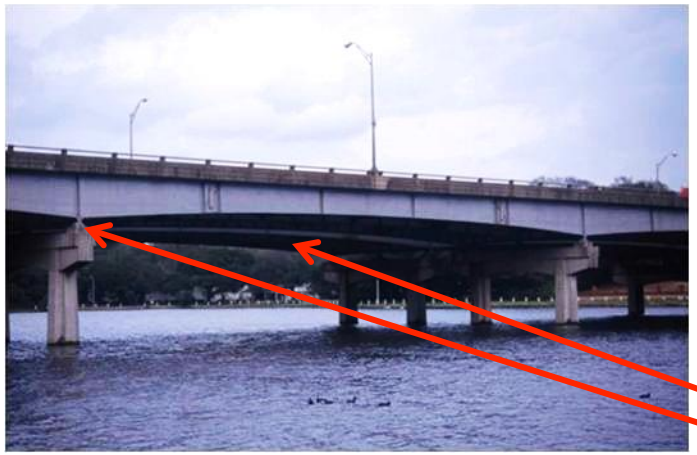

Beams are structural members designed to support loads applied perpendicularly to their axes.

Beams can be used to support the span of bridges. They are often thicker at the supports than at the center of the span.

Why are the beams tapered? Internal forces are important in making such a design decision.

Internal loadings developed in structural members

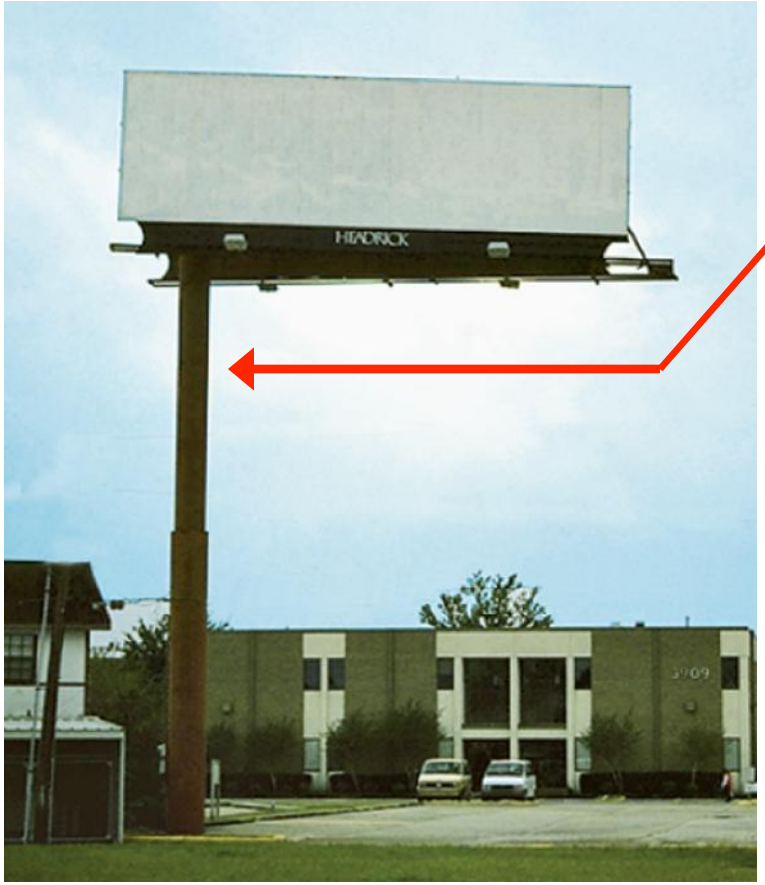

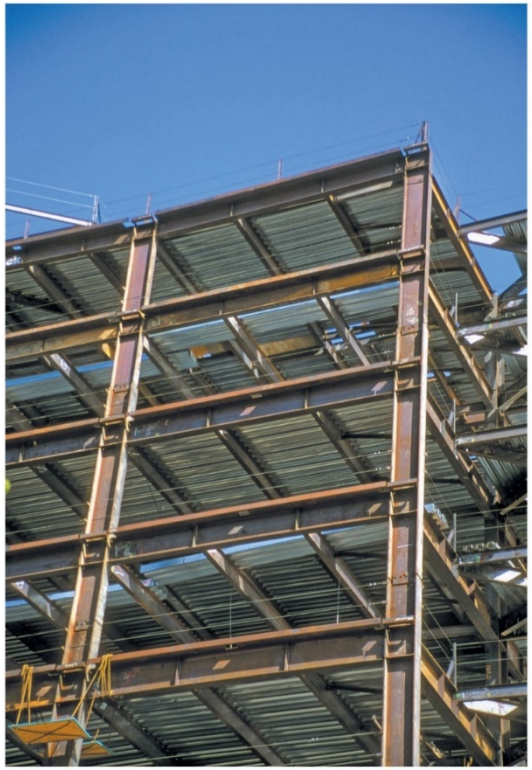

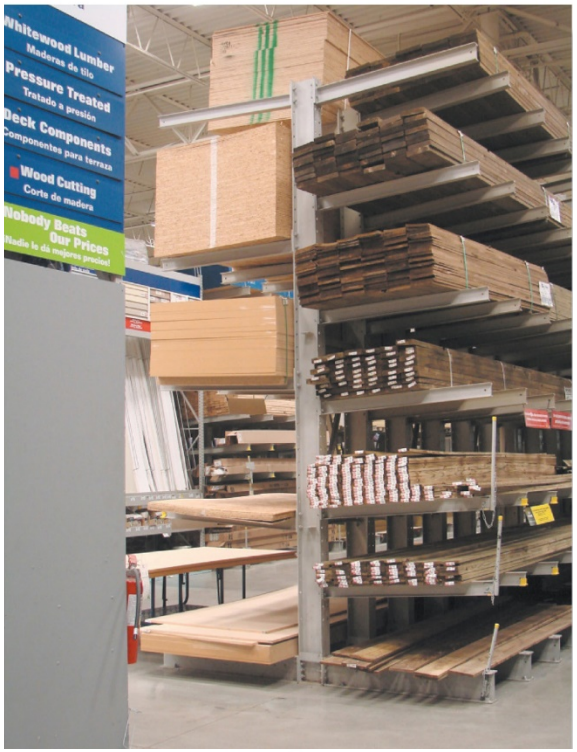

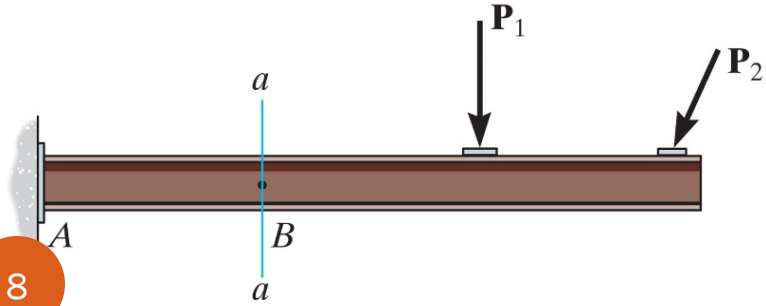

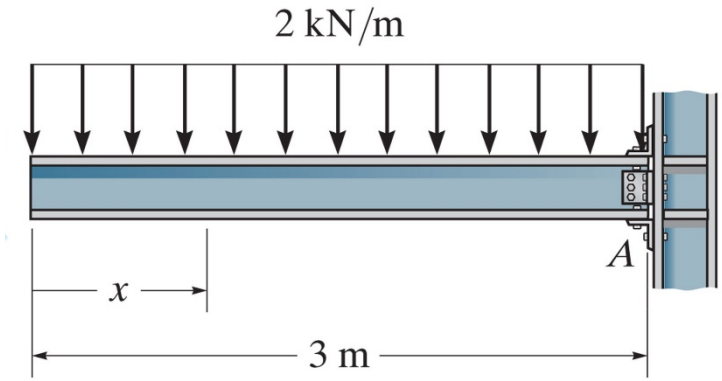

A fixed column supports these rectangular billboards.

Usually such columns are wider/thicker at the bottom than at the top. Why?

Internal loadings developed in structural members

Internal loadings developed in structural members

Structural Design: need to know the loading acting within the member in order to be sure the material can resist this loading

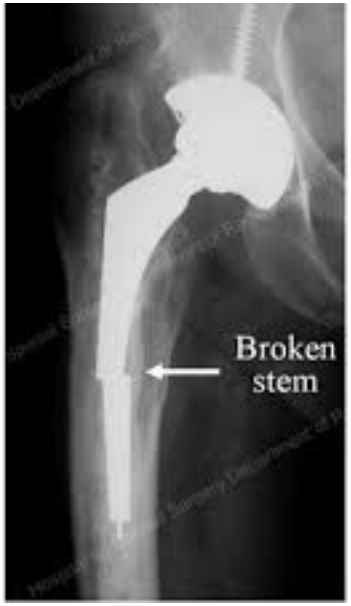

Cutting members at internal points reveal **internal forces and moments.**

Sign conventions

Positive normal force

Positive shear force

Positive moment

Procedure for analysis

1. Find support reactions (free-body diagram of entire structure)
2. Pass an imaginary section through the member
3. Draw a free-body diagram of the segment that has the least number of loads on it
4. Apply the equations of equilibrium

Find the internal forces and moments at B (just to the left of P) and at C (just to the right of P)

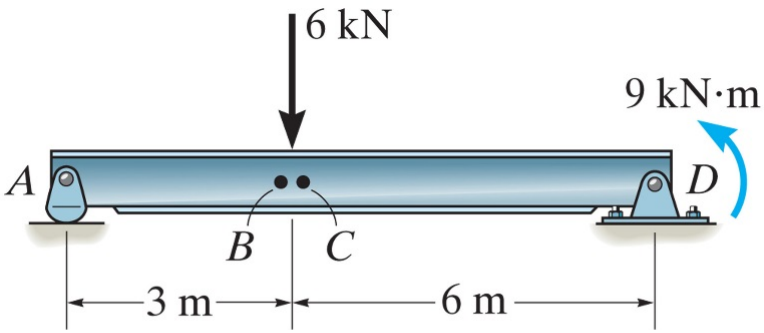

Determine the normal force, shear force, and bending moment at B.

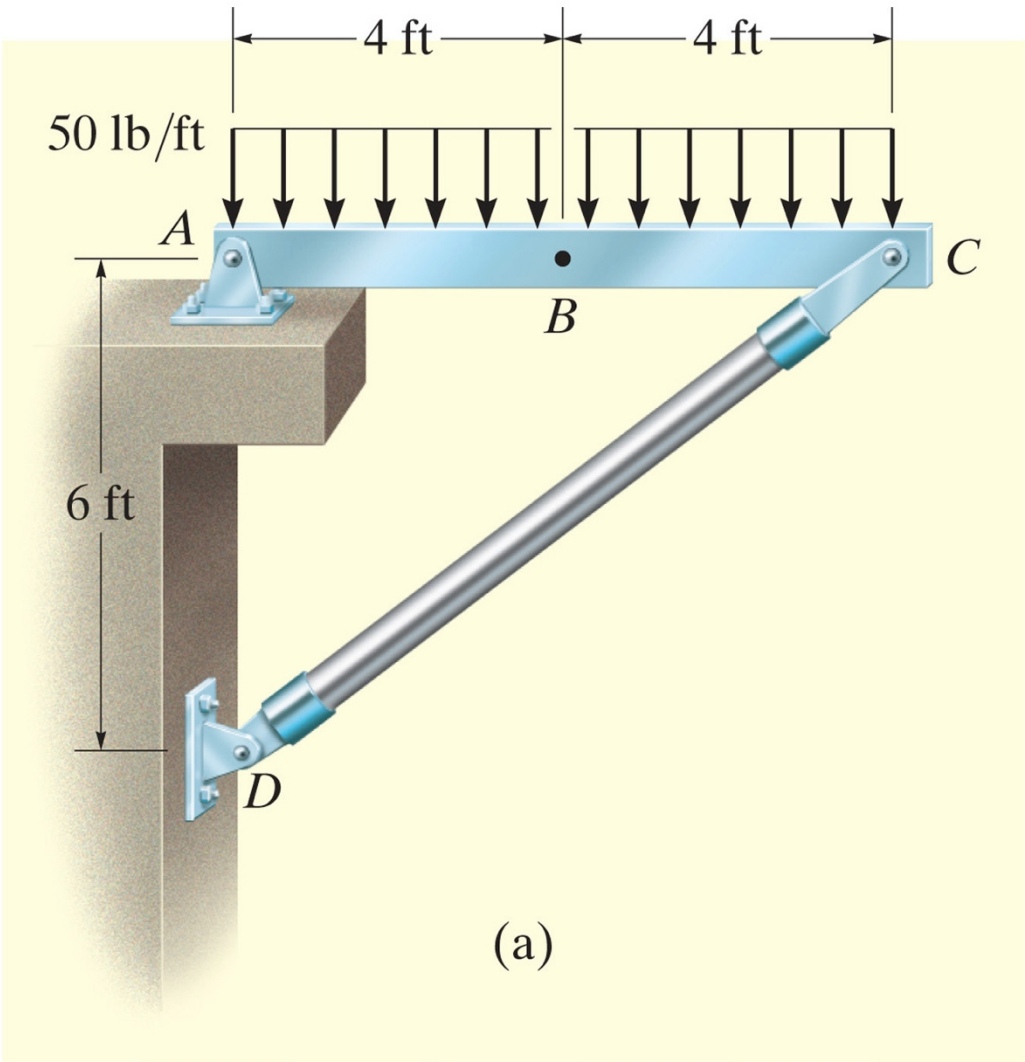

Determine the normal force, shear force, and bending moment at D.

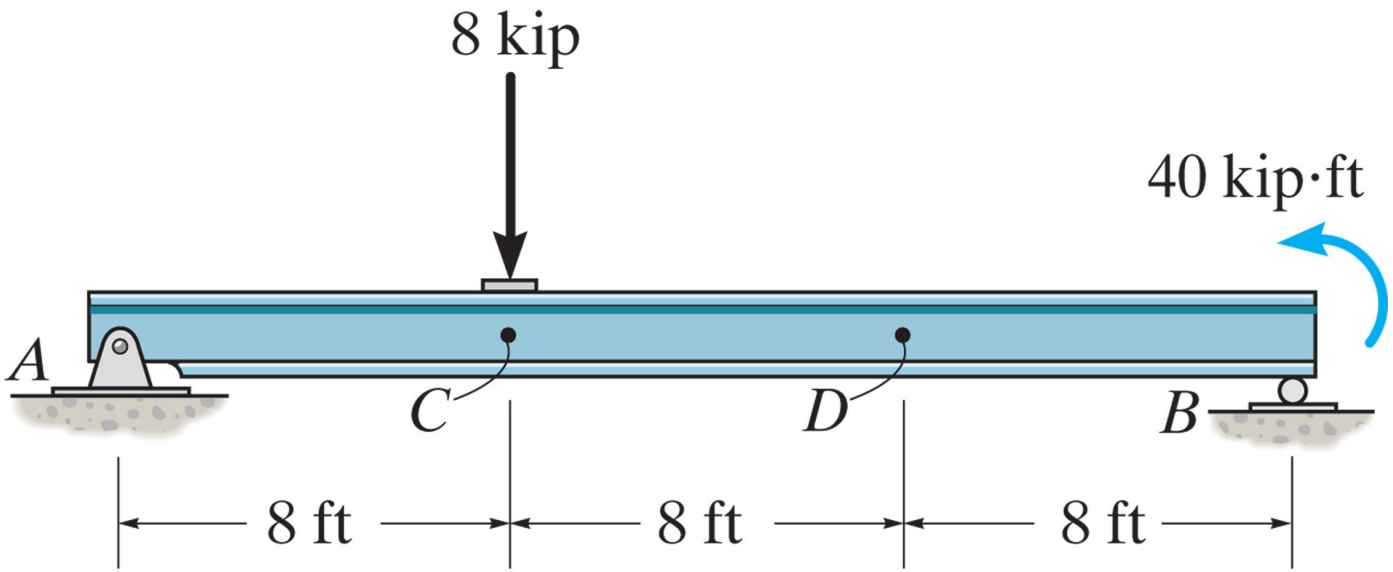